rekenen met kerst

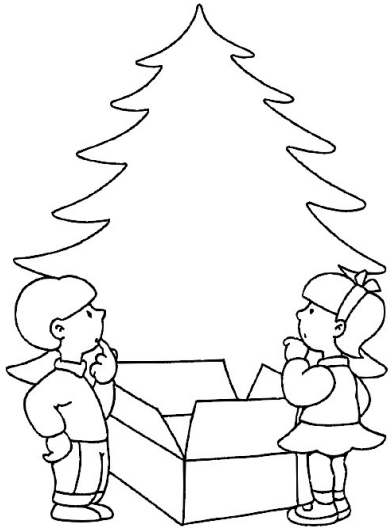

Laura en Marc weten niet meer hoeveel kerstballen er in de boom hangen. Help jij ze met tellen?

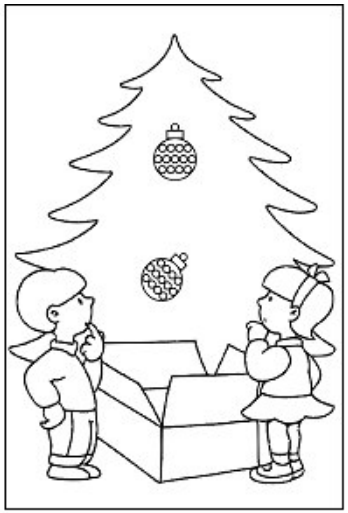
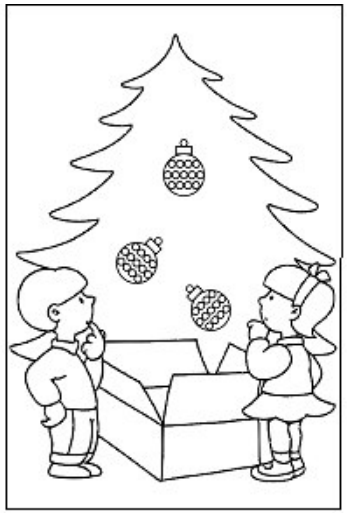

___ + ___ = ___

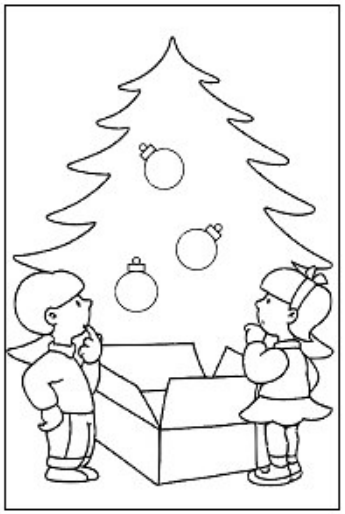
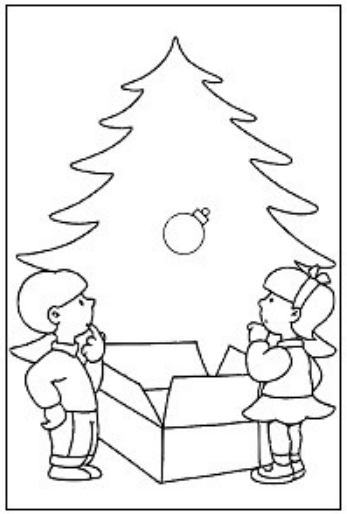

___ + ___ = ___

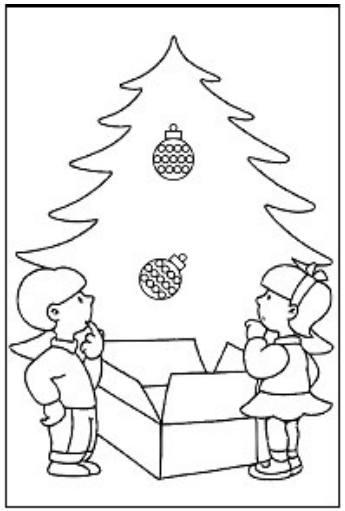
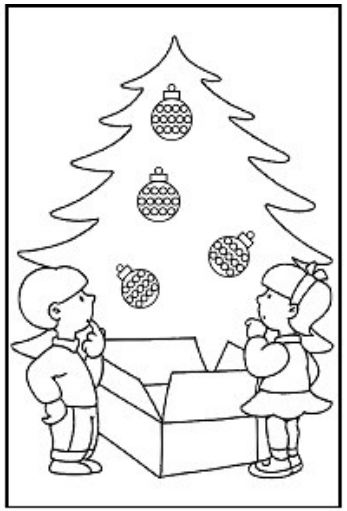

___ + ___ = ___

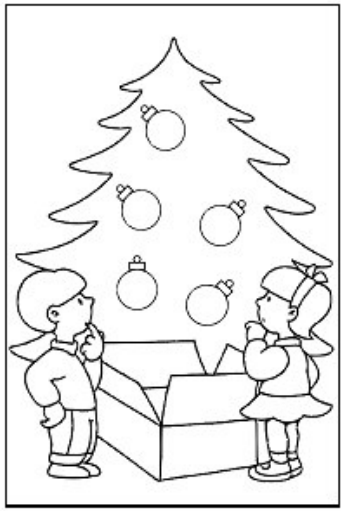
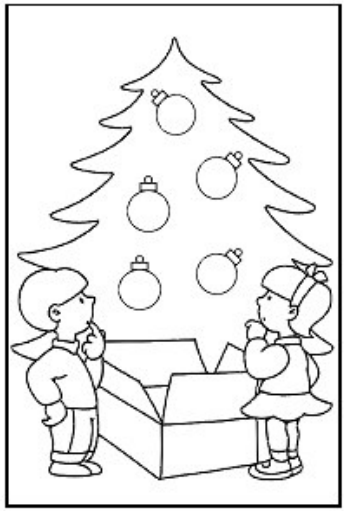

___ + ___ = ___

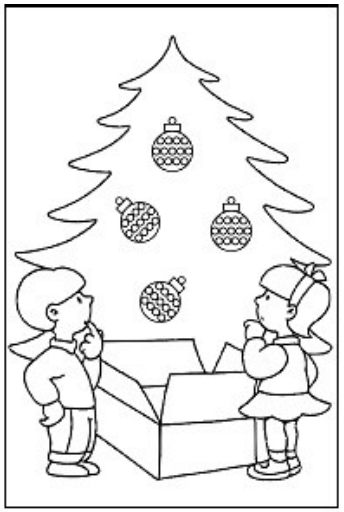
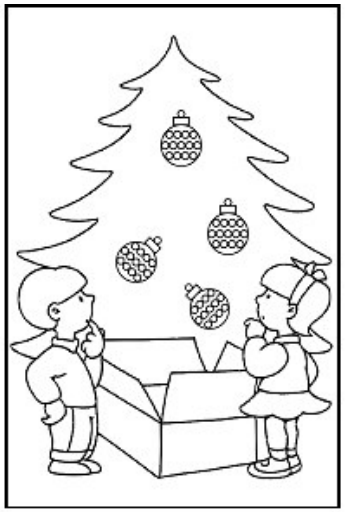

__ + __ = __

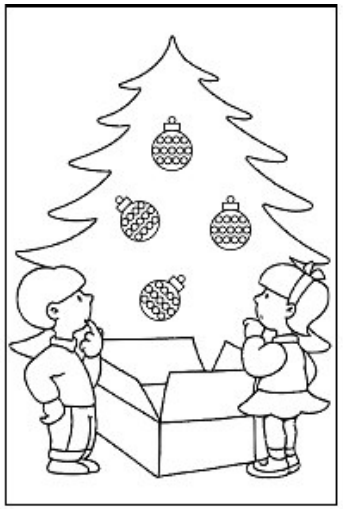
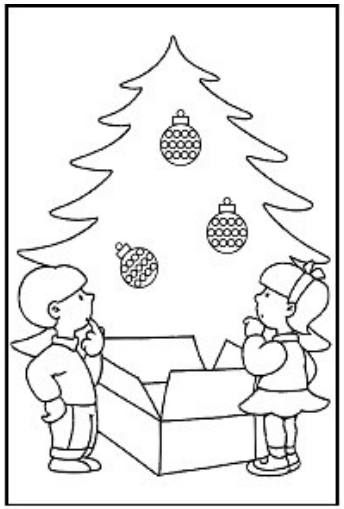

__ + __ = __

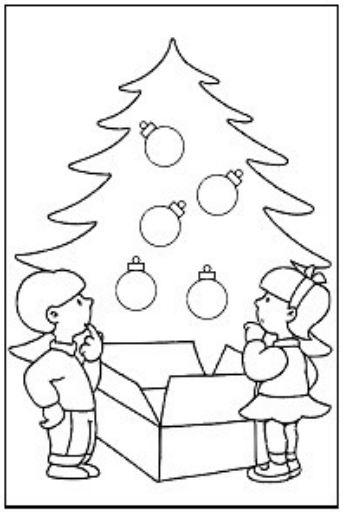
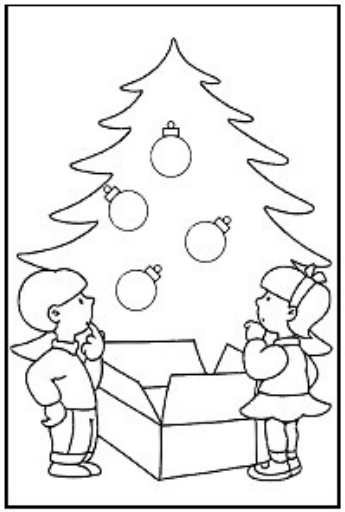

__ + __ = __

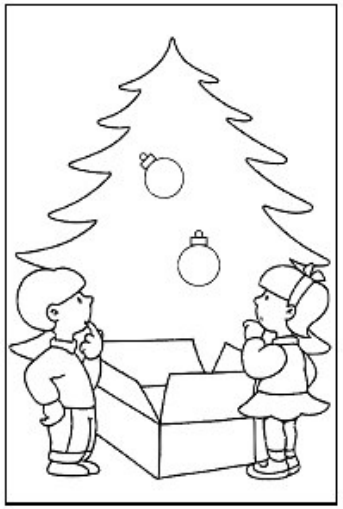
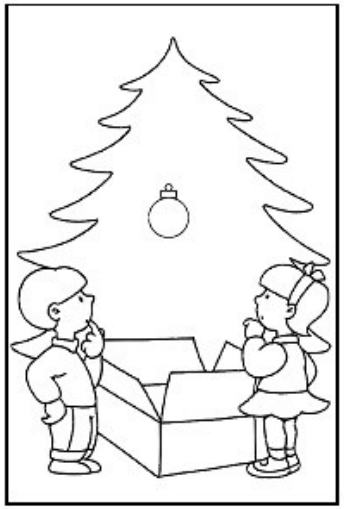

__ + __ = __